HEADTEACHER: Mr A.G. Neenan

Cross Lane, Great Barr, Birmingham, B43 6LN
Tel: 0121 357 3216 Fax: 0121 358 5523

email: headteacher@holyname.sandwell.sch.uk
website: www.holynameprimary.co.uk

"With Jesus as our guide; we love, live and learn together."

WEEKLY HOMEWORK LETTER

YEAR GROUP	4	NO.	10	DATE:	15.06.2020

FOCUS	TASK(S)	GUIDANCE
ENGLISH	The children are expected to complete daily reading, using Reading Plus. They should complete one reading lesson and one vocabulary lesson each day. https://login.readingplus.com/	The information is inside the orange homework books. Children choose the articles that interest them and follow the on screen instructions.
	Task 1 – Front Cover **You do not need to listen to any of the story today.** Look at the task below and answer the questions. Remember these are your own ideas and opinions. There are sentence starters to help you.	This week will introduce you to a new book. The activity will tell you which pages to focus on. You can listen to the author reading the book and see the pictures here - https://vimeo.com/73026206
	Task 2 – Page 1 Listen to the first page being read. Pause the video and re-read this page for yourself then focus on the illustration. Answer the questions in the activity below.	
	Task 3 – Page 2 Look at the illustration on page 2. Focus on the words – Nothing grew. Everything was broken. Use the key words given below to write a short description about this city.	
	Task 4 – Page 3 and 4 Listen to pages 3 and 4 being read and re-read the words. Think about the words carefully, how would this city make the people feel? What might they be thinking? Complete the thought bubbles in the task below.	
	Task 5 – List-poem Think about all you have discovered about the city so far this week. Use the nouns, adjectives and similes to create a list poem. There is an example for you below.	
	Spellings recent, regular, reign, separate, specially, straight, strength, suppose	Try look, cover, write, check, in your orange book and then complete the activity sheet to put the words into sentences.
MATHS	**Task 1 – Analogue to digital: 24 hour** Work your way through each slide which will teach you about using 24 hour times. There is a test at the end. http://www.skoool.com.eg/english/skoool_bundle/content/primary/maths/24_hour_time/index.html **Task 2 – Analogue to digital activity sheet** Read each question carefully and complete the activity. The answers are also provided so you can check your work. **Task 3 – Analogue to digital - 24 hour** Play the game here – select 24 hour clock and the times your are challenged by - https://mathsframe.co.uk/en/resources/resource/116/telling-the-time	This week you will continue to think about time but look at the 24-hour clock. Task 1 has lots of teaching information for you. Make sure you work through each slide in order. You can also watch the video here for some more 24-hour time information. https://www.youtube.com/watch?v=EapsfSfqeWA

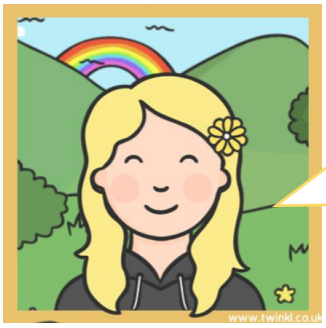

	Task 4 – Analogue to digital problems Read each question carefully and complete the activity. The answers are also provided so you can check your work. **Task 5 – Analogue to digital game** Play stop the clock. See if you can beat your own time! This week the game has 24 hour times. https://www.teachingtime.co.uk/draggames/sthec5.html	
R.E.	**Pentecost** In the celebration of the Sacraments of Baptism, Confirmation and Holy Orders Christians are anointed with the Oil of Chrism. This anointing with Chrism at Baptism, Confirmation and in Holy Orders is the giving of the Holy Spirit. Choose one of the Sacraments above and create an acrostic poem. There are two examples at the end of this document.	You could include some of the following ideas – • The qualities of oil e.g. it can heal, it can strengthen, it can protect • The fruits of the Holy Spirit e.g. joy, peace, kindness, patience, love
RESEARCH	**Geography – Temperatures across the UK** Climate is the average pattern of the weather that a place receives over 30 years. We can't make generalisations about weather conditions from one day to the next, but we can when we average out what happens over a much longer time frame. When we measure average weather conditions in a place over 30 years, we can then begin to describe its climate. In comparison to many other places in the world, the United Kingdom is a small country: we have what is called a temperate climate. However, this does not mean that the climate (average weather conditions) is the same in every place. Even in a small country, the climate of one place can be very different to the climate of another. **Activity** Explore the temperatures found across the UK in January and July in resource 1. You can then use resource 2 to find out which areas these temperatures are found in. Finally, use resource 1 and 2 to complete the tables to show which temperatures are experienced in which area of the UK.	

I have been very pleased to see more people completing their work on MyMaths, TTRockstars and Reading Plus this week! I have sent you all a TTRockstars challenge too!
Keep up the hard work.
This week I thought you might like to enter JK Rowling's competition to illustrate for her book The Ickabog. Follow the link here and ask a parent to help you.
https://www.theickabog.com/competition/

Mrs Read ☺

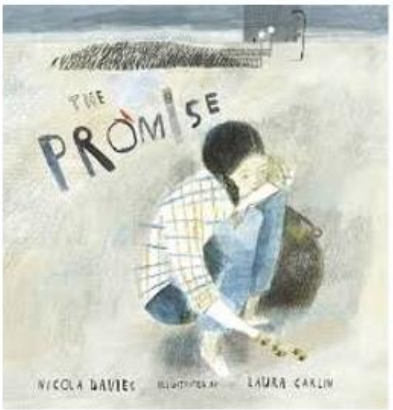

English - Task 1

Look at the title of this book, then answer the following questions. There are some sentence starters under each question to help you.

What do you think the promise might be?

I think the promise might be ...

Who might have made it and why?

I think the promise might have been made because ...

Are there any clues in the illustration on the front cover?

The clues I can see on the front cover are...

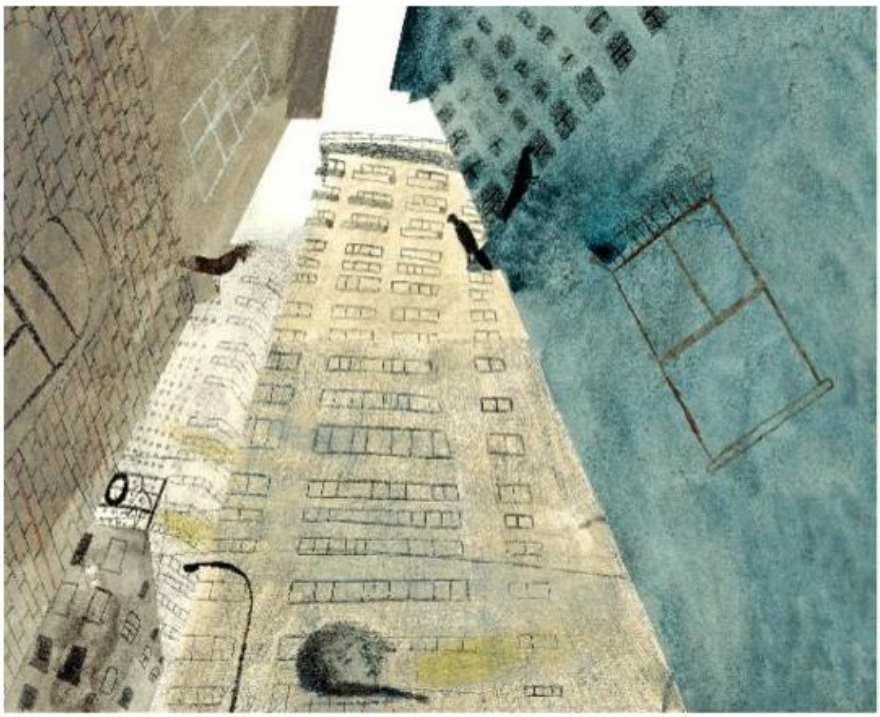

English - Task 2

What does the illustration tell us about the character?

This illustration tells me that she...

Who might she be?

I think she is...

Why is she there?

She is there because...

Where is she going?

I think she might be going...

Is she alone?

In my opinion...

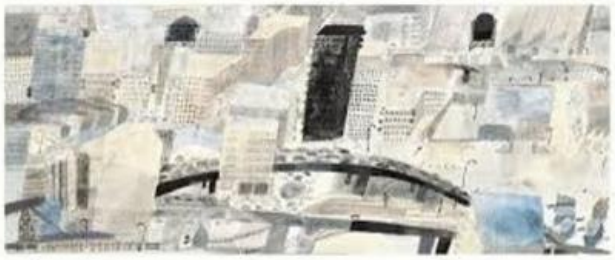

English - Task 3

Precise nouns

bridge
flyover
viaduct
railway track

Adjectives:
colour – ash, leaden, drab, granite
size - towering, sky-scraping
atmosphere - bleak, desolate, sombre, harsh

Prepositional phrases:
Amidst the …
Beneath the …

Adjectival phrases:
with rusting rails
in closely-packed rows

Similes:
like broken toys
like empty, discarded boxes

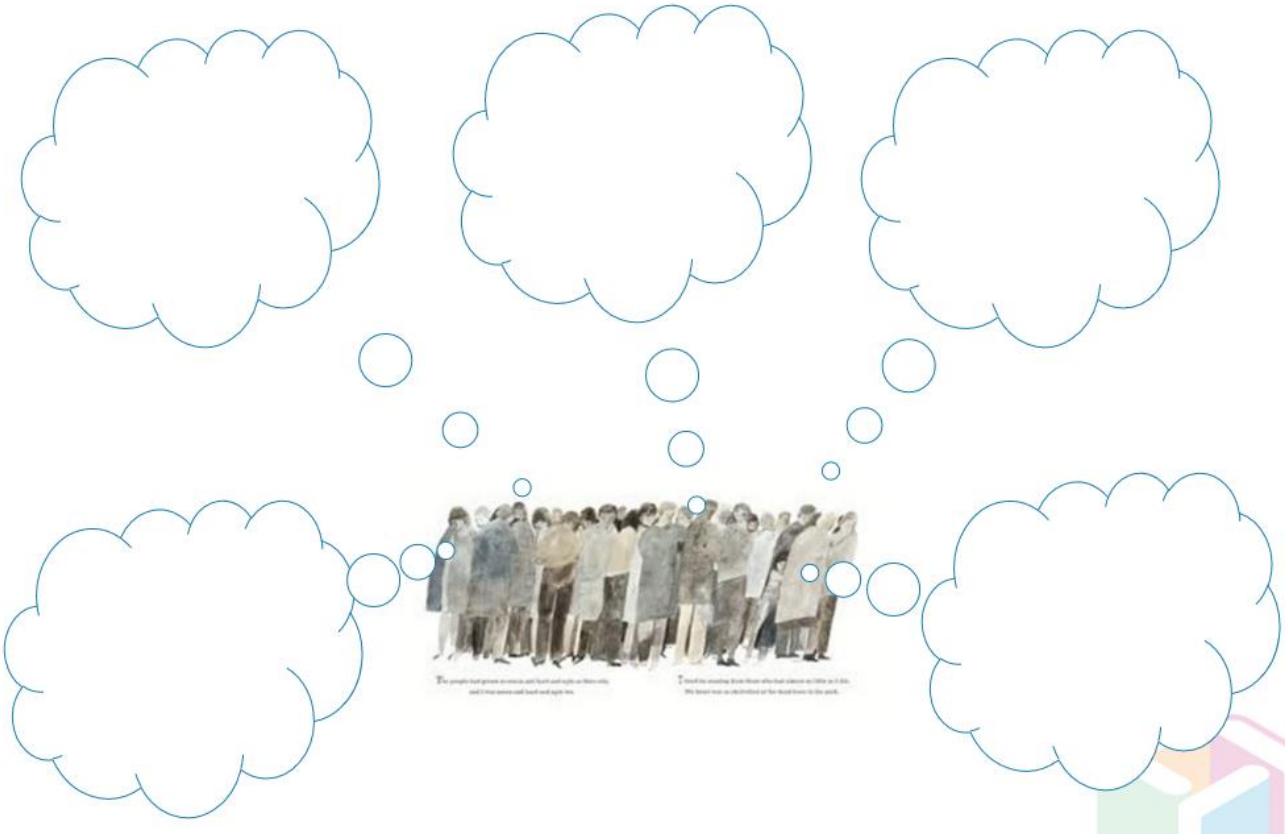

English – Task 4

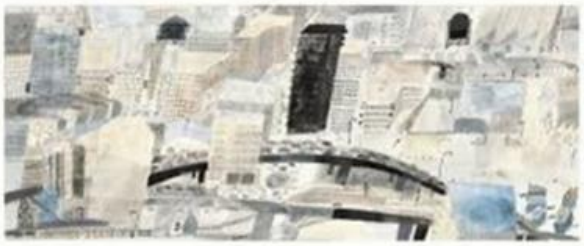

English – Task 5

In the ugly city…

Drab houses, like empty cardboard boxes, line the deserted streets

Rusty train tracks look like they haven't been used for years

Towering sky-scrapers stand in closely packed rows

Beneath the viaduct, litter gathers in huge heaps

Heavy black clouds cover the sky, casting shadows over everything

Spelling Activity

Activity Sheet

Term 2 Set 3 Week 11

Name .....

Use the words in the box below to complete the sentences.

recent	regular	reign	separate
specially	straight	strength	suppose

I ..... you would all like an extra ten minutes playtime.

In order to build up your ....., you need to train on a ..... basis.

In ..... weeks, I have been Star of the Week on three ..... occasions.

I couldn't keep a ..... face after Sprout fell off his chair .

I made this ..... for you!

Queen Victoria's ..... lasted for nearly sixty-four years.

© Copyright HeadStart Primary Ltd

Maths – Task 2

Analogue to Digital – 24 Hour

5a. Fill in the gaps on this 24-hour number line.

1 2 3 [ ] [ ] 6 7 8 9 10 11 12

[ ] 14 15 16 17 [ ] [ ] 20 21 22 23 00

VF

6a.

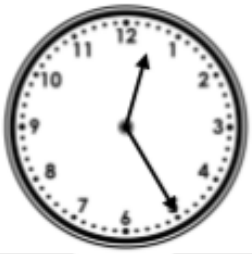

Which 24-hour time matches the time on the analogue clock?

13:25 | 01:05

00:25 | 15:05

VF

7a.

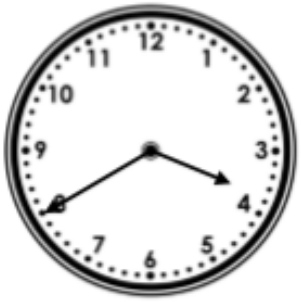

If a clock shows this time, the time could be 14:40; true or false?

VF

8a.

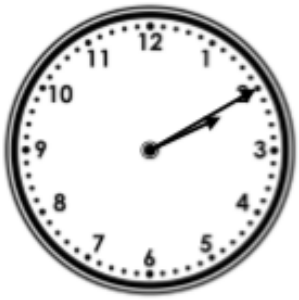

Look at this clock. Write the 24-hour time it would match in the morning and the evening.

VF

Analogue to Digital – 24 Hour

5b. Fill in the gaps on this 24-hour number line.

1 2 3 4 5 [ ] 7 [ ] 9 10 [ ] 12

13 14 15 16 [ ] 18 19 20 [ ] 22 23 00

VF

6b.

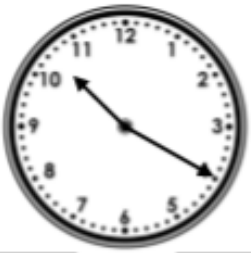

Which 24-hour time matches the time on the analogue clock?

10:40 | 22:20

20:20 | 20:40

VF

7b.

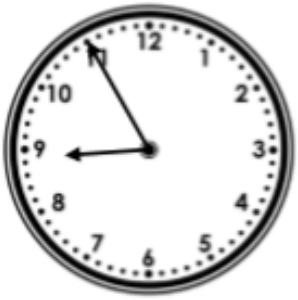

If a clock shows this time, the time could be 20:55; true or false?

VF

8b.

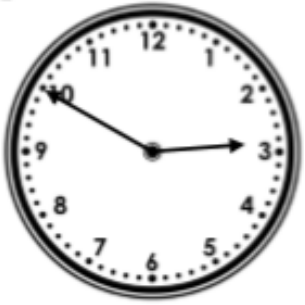

Look at this clock. Write the 24-hour time it would match in the morning and the evening.

VF

Maths – Task 4

Analogue to Digital – 24 Hour

1a.

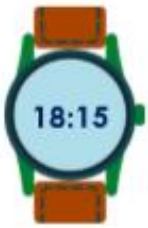

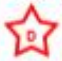

The town hall clock is analogue. It chimes every hour. Ravi looks at the time on his smartwatch.

If Ravi waits until the next time the town hall clock chimes, how many chimes will he hear? Explain why.

PS

2a.

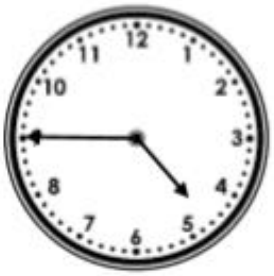

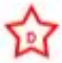

Tali was supposed to be at her house at 16:45. Here is the time she arrived.

Tali

Did Tali arrive on time?

PS

3a.

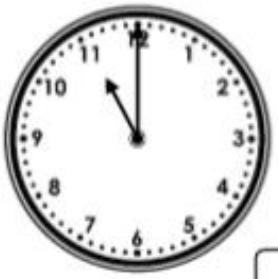

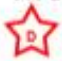

The school clock is stuck.

Murray	Joe
11:00	10:00
23:00	22:00

Explain who has correctly guessed the two times the clock could be showing.

R

Analogue to Digital – 24 Hour

1b.

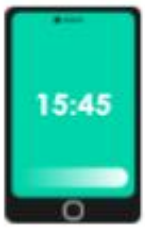

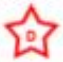

The town hall clock is analogue. It chimes every hour. Cassie looks at the time on her smartphone.

If Cassie waits until the next time the town hall clock chimes, how many chimes will she hear? Explain why.

PS

2b.

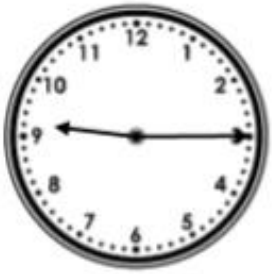

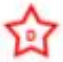

Jay was supposed to be at the cinema at 21:30. Here is the time he arrived.

Jay

Did Jay arrive on time?

PS

3b.

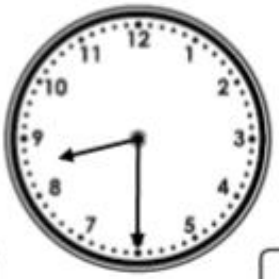

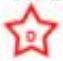

The school clock is stuck.

Heather	Ivy
08:30	08:30
22:30	20:30

Explain who has correctly guessed the two times the clock could be showing.

R

Maths – Answers

Task 2

5a.

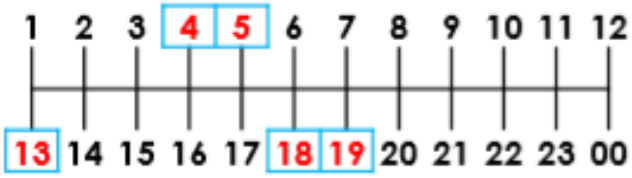

6a. 00:25
7a. False
8a. 02:10, 14:10

5b.

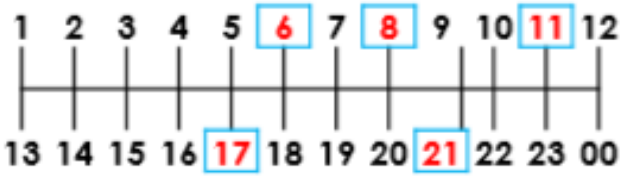

6b. 22:20
7b. True
8b. 02:50, 14:50

Task 4

1a. 7 chimes. The next hour will be 19:00, which is 7pm, so he will hear 7 chimes.
2a. Yes, Tali arrived on time.
3a. Murray has correctly guessed the two times. Explanations can focus either on his answer or the mistakes of the other child.

1b. 4 chimes. The next hour will be 16:00, which is 4pm, so she will hear 4 chimes.
2b. Yes, however, Jay arrived 15 minutes early.
3b. Ivy has correctly guessed the two times. Explanations can focus either on her answer or the mistakes of the other child.

Resource 1: UK Temperature maps

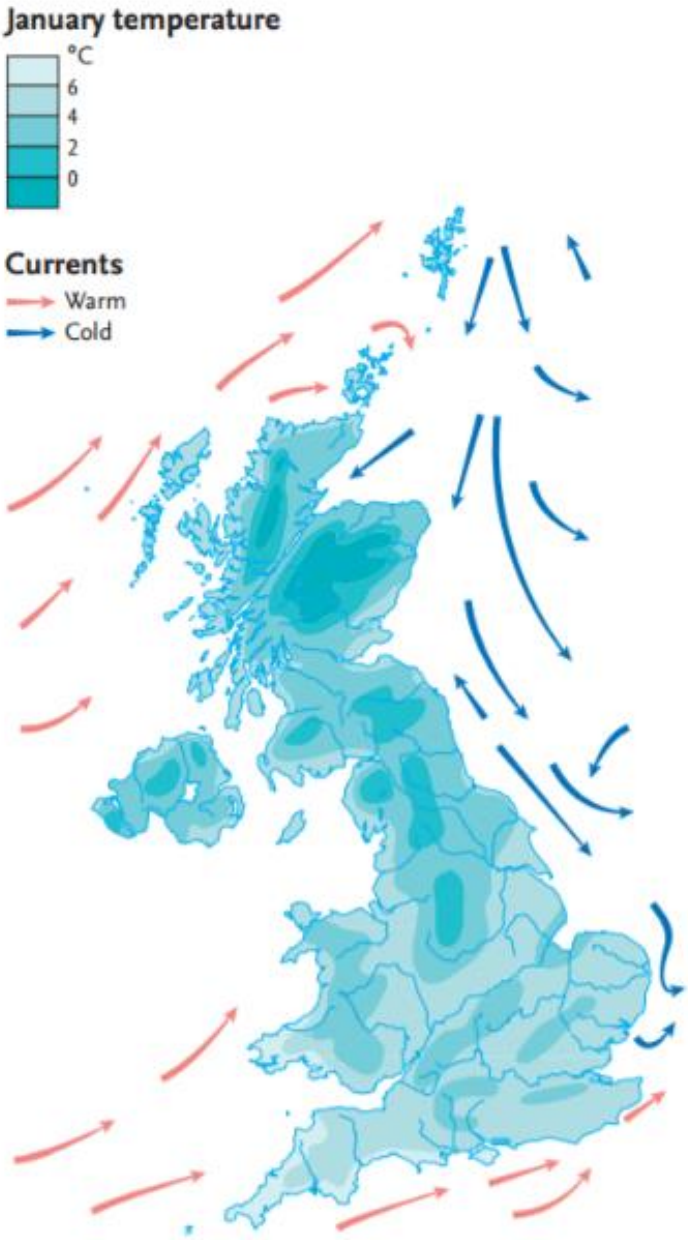

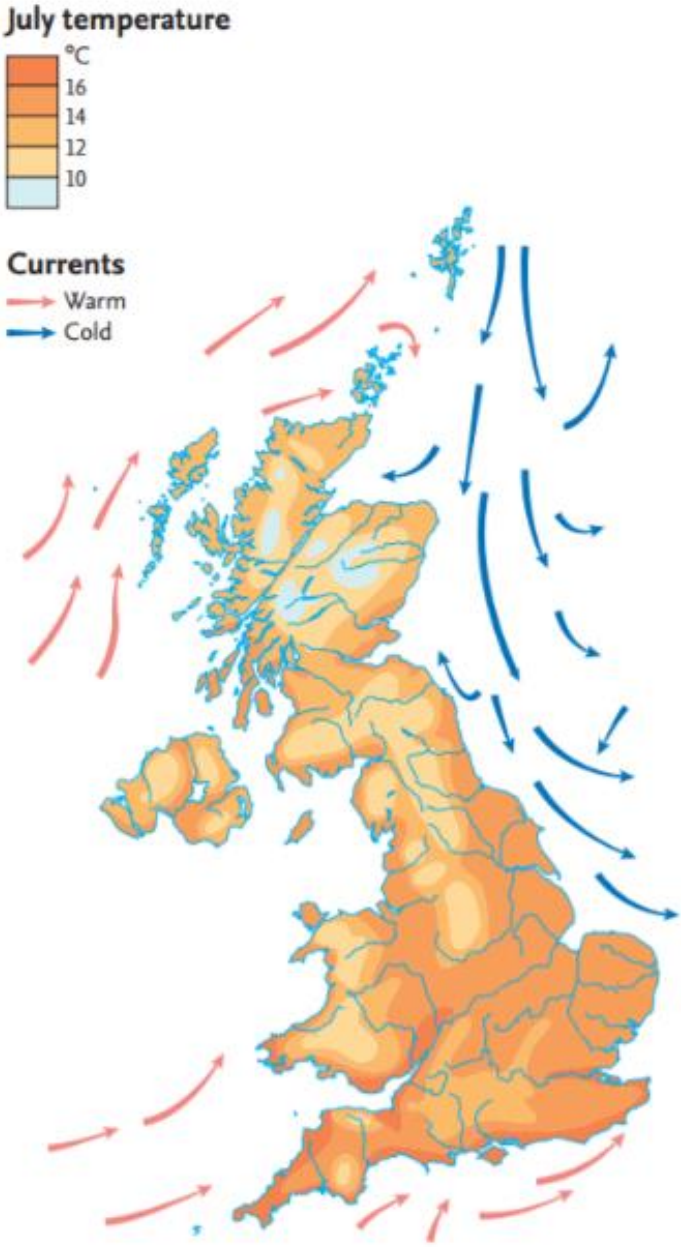

Resource 2: United Kingdom – countries and areas

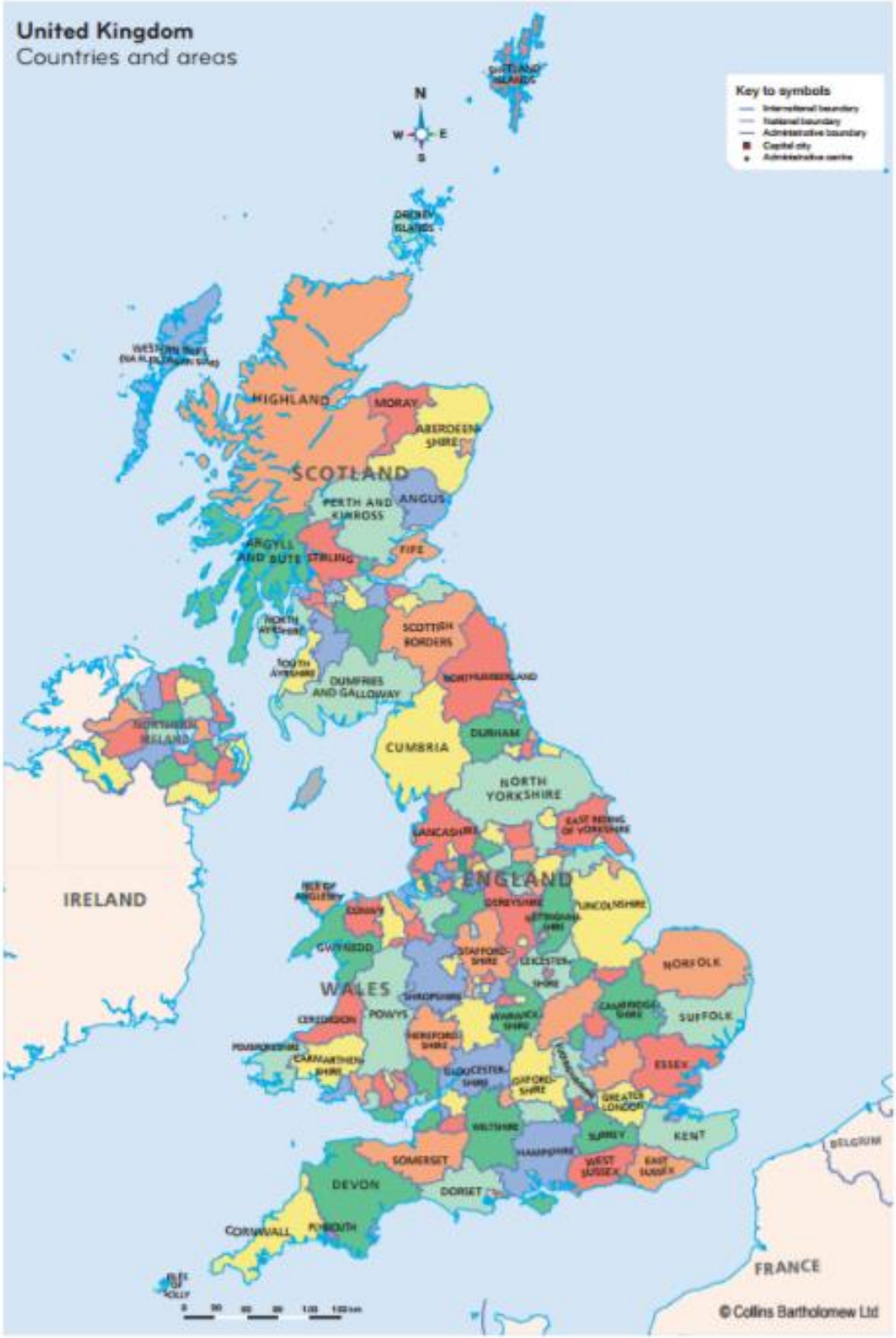

Resource 3: January and July temperatures

January temperatures in the United Kingdom

Name of an area which includes places with an average temperature below 0 °C	
Name of an area which includes places with an average temperature 0–2 °C	
Name of an area which includes places with an average temperature 2–4 °C	
Name of an area which includes places with an average temperature 4–6 °C	
Name of an area which includes places with an average temperature over 6 °C	

July temperatures in the United Kingdom

Name of an area which includes places with an average temperature below 10 °C	
Name of an area which includes places with an average temperature 10–12 °C	
Name of an area which includes places with an average temperature 12–14 °C	
Name of an area which includes places with an average temperature 14–16 °C	
Name of an area which includes places with an average temperature over 16 °C	

RE guidance

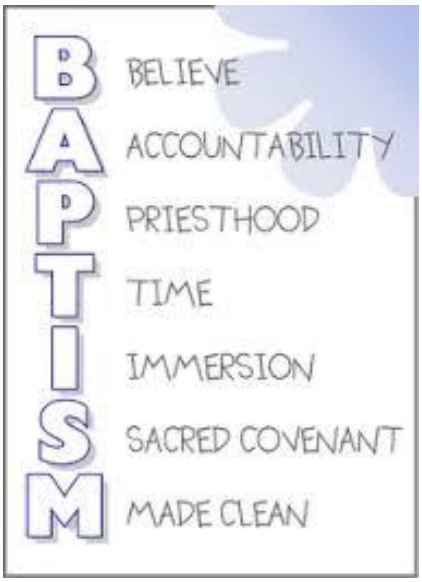
B BELIEVE
A ACCOUNTABILITY
P PRIESTHOOD
T TIME
I IMMERSION
S SACRED COVENANT
M MADE CLEAN

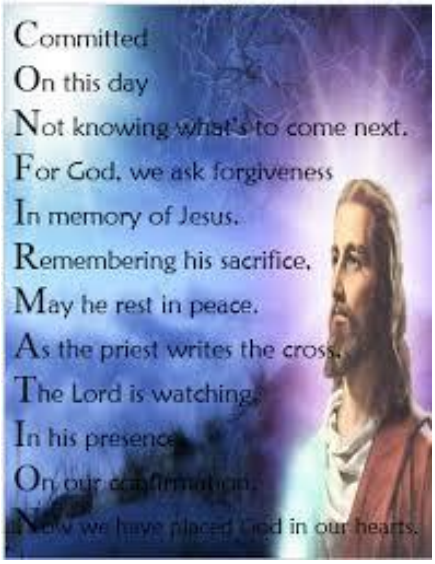
Committed
On this day
Not knowing what's to come next.
For God, we ask forgiveness
In memory of Jesus.
Remembering his sacrifice,
May he rest in peace.
As the priest writes the cross,
The Lord is watching,
In his presence
On our confirmation.
Now we have placed God in our hearts.